Name: [redacted]

Set 6: Subtract Two-Digit Numbers

Find the difference. Show your work.

1. 363 − 127
2. 472 − 298
3. 629 − 534
4. 795 − 737 =
5. 536 − 474
6. 589 − 364

Set 7: Add Several Two-Digit Numbers

Find the sum. Show your work.

1. 27 + 25 + 13 + 35 = ?
2. 34 + 52 + 26 + 15 = ?

27 + 25 + 13 + 35 = ...

34 + 52 + 26 + 15 = ...

©Curriculum Ass[redacted] permitted.

Set 3: Measure with Different Units

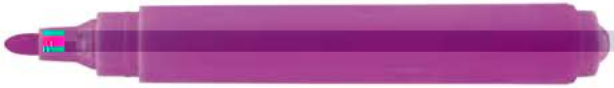

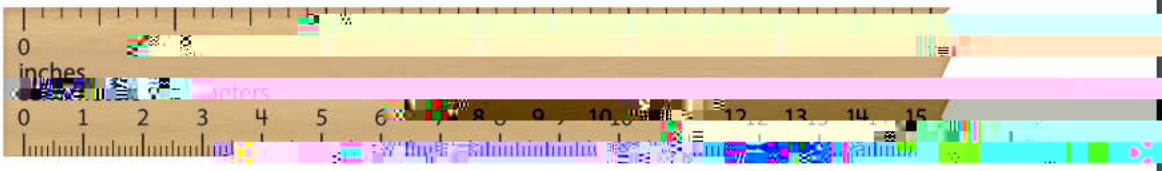

Use this marker to solve the problems.

1. The marker is about ..... centimeters long.
2. The marker is about ..... inches long.

Set 4: Estimate Length

Solve the problems.

1.

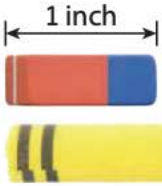

Estimate the length of the crayon.

About ..... inches.

2.

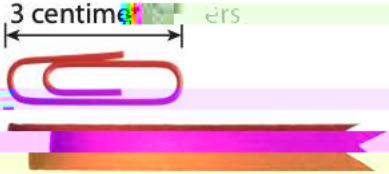

Estimate the length of the ribbon.

About ..... centimeters.

©Curriculum Associates, LLC Copying is not permitted.

Name: _____

Set 5: Compare Lengths

Solve the problems.

1.

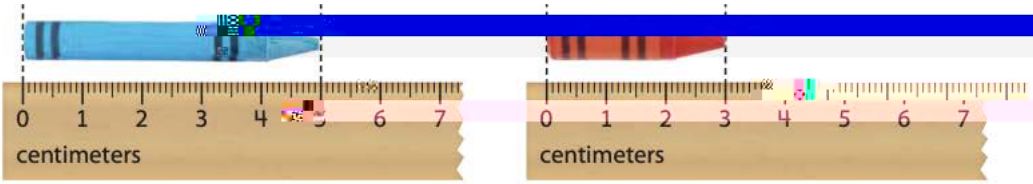

Write the length of each crayon.

..... centimeters ..... centimeters

2. Complete the equation to compare the lengths of the crayons above.

..... − ..... = ?

3. How much longer is the blue crayon than the red crayon?

..... centimeters

4.

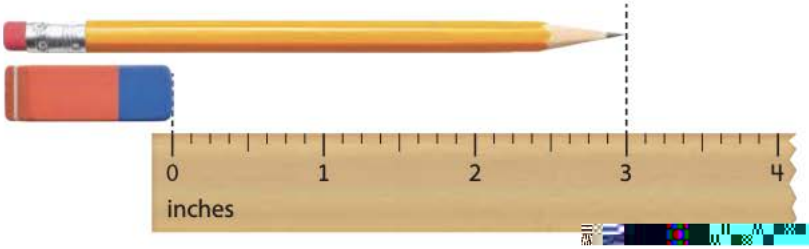

How many inches shorter is the eraser than the pencil?

The eraser is ..... inches shorter than the pencil.

5.

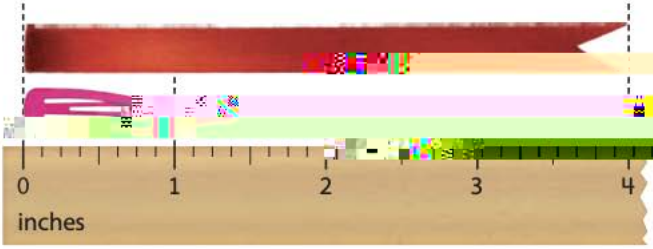

How much longer is the ribbon than the hair clip?

The ribbon is ..... inches longer than the hair clip.

©Curriculum Associates, LLC Copying is not permitted.